MÁS ACTIVIDADES

1. Completá con la fracción representada en cada caso.

a.

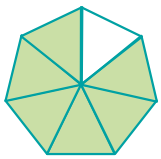

b.

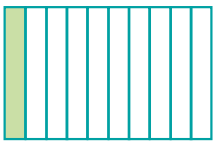

c.

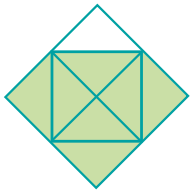

d.

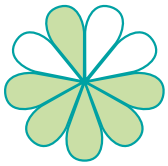

e.

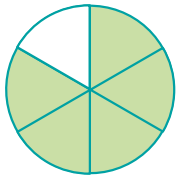

f.

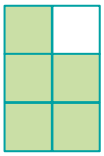

2. Observá las representaciones e identificá la fracción correspondiente a cada una. Luego, rodeá con el mismo color las representaciones equivalentes.

a.

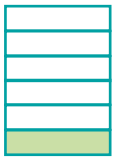

b.

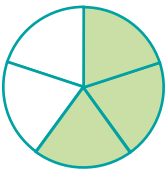

c.

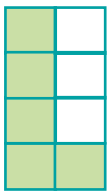

d.

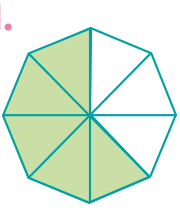

e.

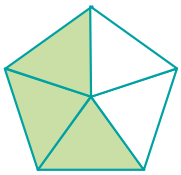

f.

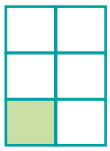

g.

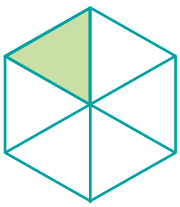

h.

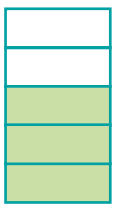

i.

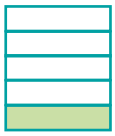

j.

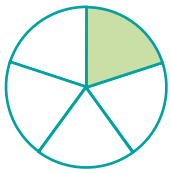

k.

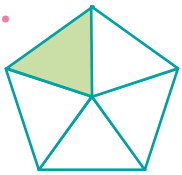

l.

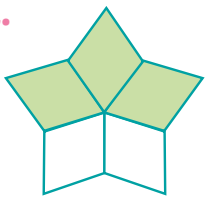